D.A.V. Police Public School

(Under the direct control of D.A.V. College Managing Committee, New Delhi)
)-educational, English Medium School (to be upgraded up to Senior Secondar

Police Line, Narnaul-123001(Haryana)

E-mail: davppsnnl@gmail.com, Website: www.davppsnnl.in
Contact No. 01282-254253,254255, 9811459135

Summer Vacations Homework and Assignments

Class IV

HOMEWORK

English:

1. **English Reader – Unit 1- Sports-** A True Friend and Mix-up at Birth, learn
2. Complete your books and notebooks and learn the syllabus that we have done.
3. **Writing section** – My Self and My School, learn
4. Write 15 pages of handwriting in holidays homework notebook.
5. Read one page of English Reader daily and underline new words. Find out their meaning daily.
6. **Activity work-** Paste 5 pictures of any famous cricketers and write their names in a scrap book.

1. **Life Skill Activity:**

   i. In a corner of your balcony, keep two bowls

   ii. Put grains or seeds in one and water in the other

   iii. Watch the birds feed.

   iv. Remember to replace the water every day and clean the bowls regularly.

   v. Take snaps of these birds.

Hindi : पुस्तक का नाम (भाषा माधुरी, भाषा अभ्यास)
क .पाठ 1 फैलती चप्पलें (भाषा माधुरी, भाषा अभ्यास पूरा याद करो)
पाठ 2 उलटा-पुलटा (भाषा माधुरी, भाषा अभ्यास पूरा याद करो)
ख. पंद्रह सुलेख लिखो।
ग . विलोम शब्दों से संबंधित चार्ट बनाओ।

Mathematics:

- Make a scrapbook, the cover page of which should be designed using 2D and 3D geometrical shapes.
- Complete your work with neat and legible handwriting.
- Do complete your fair notebooks upto Unit-3 (Page No. 1 to 35)

1. Healthy body is essential for each and every human being. Hence to keep your mind, body and soul fit one should adapt practicing physical activities on a regular basis. You are required to maintain a table in your scrapbook for recording :

   The total number of skipping done with the help of a skipping rope every day for 10 consecutive days .From the table, answer the following-

   a) Write the numbers in ascending order.

   b) Write the numbers in descending order.

c) Write number names of each number.

d) What is the greatest number?

e) What is the smallest number?

f) What is the product of the greatest and smallest numbers?

2. Make a formula booklet containing tables up to 20 and properties of addition, subtraction and multiplication.
3. Practice the content done in the classes.
4. Make a geometrical rangoli in your scrapbook.
5. Print and solve the worksheet given below and paste it in class work notebook.
6. Make a chart of tables 2 to 25 on A3 size sheet.

General Science:

- **Complete your notebook and cover it.**

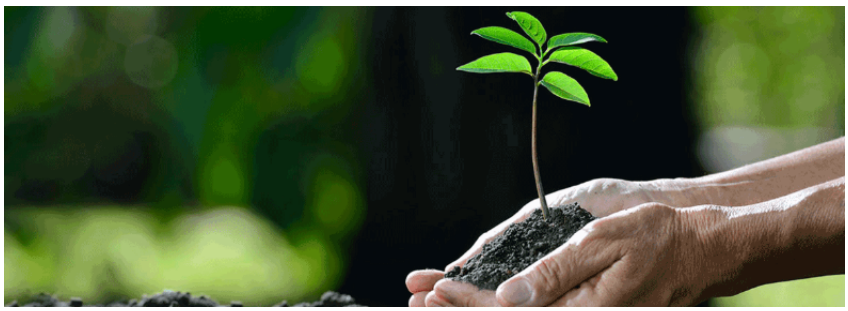

- **The World Environment Day is on 5th June**. Adopt a plant near your house or grow a plant in a pot and place it in your house. Do the following to take care of your potted plants.

a. Water your plant daily. ☐

b. Keep the plant near the window for proper sunlight. ☐

c. Provide it good manure. ☐

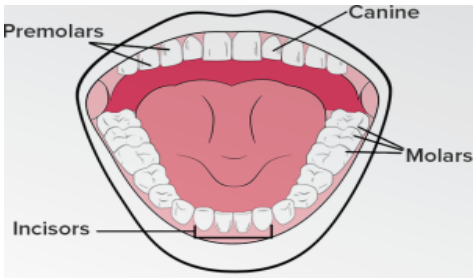

- A face looks beautiful with the shining and bright teeth. We eat food with the help of our teeth. Take an apple and stand in front of the mirror. Take a bite and find out the following:

a. Which teeth did you see to bite?

b. Which teeth did you use to chew?

c. Which teeth did you use to crush?

- Prepare a Balanced Diet chart for children between the age group of 1-12 years. The diet chart should clearly mention the different types of seasonal and economical food items, which are nutritious and not junk and that can be consumed in breakfast, lunch and dinner. Paste related pictures to make the diet chart attractive and informative. Use A3 size sheet for the above activity.
- Revise lesson 1, 2 and complete the given assignment in fair notebook scrapbook.

Social Science: Lesson- 1 Family Relationships Lesson-2 Sensitivity Towords Others (Learn It)

G.K: Book page 1 to 30. Learn and complete one page daily.

Natik Sikhsha : आर्य समाज के दस नियम लिखने व याद करने।
प्रतिदिन का एक सुलेख लिखना।
आर्य समाज से सम्बंधित लिखवाए गए प्रश्नों को याद करो।
स्वामी दयानंद के बारे में एक लेख लिखों।व याद करो।
किन्हीं पांच महापुरुषों के बारे में जिन्हें आप अच्छे से जानते हो। अपने विचार व्यक्त कीजिए।

ASSIGNMENT

Subject English:

A. Match words having opposite meanings.

i)	rivals	a)	hard
ii)	happy	b)	sweet
iii)	soft	c)	friends
iv)	bitter	d)	clean
v)	up	e)	sad
vi)	dirty	f)	down

B. Correct the spellings of the words given below and rewrite them.

i) teachor _____

ii) jealos _____

iii) determinned _____

iv) gilty _____

v) biterly _____

vi) desserve _____

C. Write 'T' for true and 'F' for false statements.

i) Sunil Gavaskar would probably have been a fisherman if Nan-kaka had not visited the hospital.

ii) Sunil has a hole in his right ear-lobe.

iii) Sunil was located sleeping beside his mother.

iv) The babies got exchanged while they were being given bath.

D. Answer the following questions.

i) Why was Rahul not happy even after winning the race?

ii) What warning did the Principal give Rahul?

iii) Why was Mr. Narayan Masuvekar horrified on his second visit to the hospital?

iv) Where was the baby found?

v) What would have happen if Nan-kaka had not visited the hospital again?

Subject: Hindi

प्रश्न-1. निम्नलिखित प्रश्नों के उत्तर दीजिए-

क. दादी मां ने सुप्पंदी को क्या लाने के लिए कहा?

ख. कौन-से से व्यक्ति सुख पाते हैं?

ग. गिरने पर हिम्मत क्यों नहीं हारनी चाहिए?

घ. दादी मां ने चप्पलों को बदलवाने के लिए क्यों कहा?

प्रश्न-2. निम्नलिखित शब्दों के अर्थ लिखो- तरकीब,क्षण,गायब,झटपट

प्रश्न-3. निम्नलिखित शब्दों के विलोम शब्द लिखो-

जीवन,सुख,उलटे, अपने

प्रश्न-4. नीचे दिए गए शब्दों से रिक्त स्थानों की पूर्ति करो-

झुलसना, उबलना,जलना,खौलना

क. मां ने आलू_____रख दिए।

ख. सारे कागज _____गए।

ग. पानी_____ गया है।

घ. भाप से मेरा हाथ _____गया।

प्रश्न-4. निम्नलिखित शब्दों के समान लय वाले शब्द लिखिए-

डाली,चल,झटक,जब

प्रश्न-5. नीचे दी गई शब्द लड़ी आगे बढ़ाइए-

चींटी- टीन-।-।-।-।-।-।-।-।-।-।-।

प्रश्न-6. जीवन मूल्य पर आधारित प्रश्न-

जीवन में आई कठिनाइयों से न घबराकर बंदर, गिरगिट,चीटे, छिपकली आदि सब आगे बढ़ते हैं, क्योंकि कोशिश करने वालों की कभी हार नहीं होती। क्या आप इस बात से सहमत हैं? क्यों/ क्यों नहीं? बताइए।

Subject: Mathematics

Q1. Fill in the blanks:-

a) 4526 + 127 = _____ + 4526

b) 79167 + _____ = 79167

c) 96125 - 0 = _____

d) 8218 – 8218 = _____

Q2. Answer the multiple choice questions (M.C.Q):-

1) 5775 + 0 is

(a) 0 (b) 5775 (c) none of them

2) 37251 + 98 = _____

(a) 37349 (b) 72349 (c) 27398

3) 9000 – 4000 = _____

(a) 5000 (b) 4000 (c) 3000

4) Predecessor of 94875 is

(a) 94876 (b) 94874 (c) 94879

Q3. Solve the sum. Then find them answer in user word.

a) 680 - 480 =_____ e) 70 × 1= ____

b) 8000 ÷100 =_____ f) 4280 – 4260 = ____

c) 10 × 10 × 1=_____ g) 330 + 1 – 70 = _____

d) 6000 – 5950 = _____ h) 60,000 + 40,000= _____

T	P	S	E	V	E	N	T	Y	D	F	H	H	F	H	F
W	J	E	I	H	J	F	C	H	B	I	M	X	R	F	I
O	K	N	G	M	P	M	P	Q	A	F	L	A	M	L	V
H	F	G	H	G	I	N	O	W	S	T	K	S	N	K	E
U	H	D	T	H	T	W	E	N	T	Y	J	D	H	J	H
N	D	H	Y	U	Y	B	I	E	S	F	H	F	U	H	U
D	D	J	M	H	O	N	D	R	E	D	G	G	N	G	N
R	D	K	H	G	T	V	U	R	V	R	F	H	D	F	D
E	G	L	A	K	H	C	Y	T	E	E	D	J	R	D	R
D	H	F	X	D	E	X	T	Y	N	W	S	K	E	S	E
J	Y	Y	B	B	W	Z	R	Y	T	Q	A	L	D	A	D

Subject- General Science

Q.1 Fill in the blanks.

1. Tongue is used for_____ and _____.
2. Flies can transfer_____ to uncovered food.
3. Roots absorb_____ and _____ for the plant.
4. _____ and _____are edible roots.

Q. 2 Tick the correct option.

1. Riya's mother is thirty two years old. She is likely to have-
(a) 20 permanent teeth (b) 20 temporary teeth (c) 32 permanent teeth
(d) 32 temporary teeth
2. The food gets completely digested in the-
(a) Mouth (b) Stomach (c) Small intestine (d) Large intestine
3. This plant has a tap root-
(a)Banana (b) Grass (c) Wheat (d) Rose
4. These plants have breathing roots-
(a) Mangrove (b) Apple (c) Neem (d) Peepal

Q. 3 Define the following terms:-

Digestion, saliva, erect, tapers

Q. 4 Write the true false for the following statement.

1. Beans and rose have fibrous roots.
2. All roots are edible.
3. Roots do not get sufficient oxygen in marshy areas.
4. Carrot and beetroot store food in them.

Q.5 Answer the following question in brief.

1. Write any difference between milk teeth and permanent teeth.
2. Name the two different types of roots.
3. What do you mean by the term ‘digestion’?
4. Why do aerial roots need to come out of the soil?

Subject: Social Science

*Read lesson and try to solve the assignment.

1. What is the first school called?
2. What is a joint family?
3. What is a nuclear family?
4. Name the types of family.
5. List good habits that you have learnt from your family.
6. Who invented Braille language?
7. Name the language that is taught to deaf children.
8. Where are good citizens made?
9. What do you mean by society?
10. Who are called special children?

Q- 2Match the following:--

Visually impaired	relieves stress
Hearing impaired	bonds of love
Family	opportunities
Special children	use of touch
Meditation	sign language

Q-3 Try to find out these statements are T/F

a) Treat all the members with respect.
b) Forgive and forget.
c) Spend quality time together.
d) Many old people become hard of hearing.
e) Good citizens are made at home.